1 **Which chick has two worms less than 6 worms?**

(A) 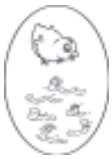 (B) 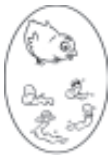 (C) 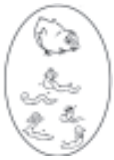 (D) 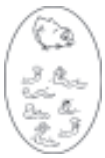

2

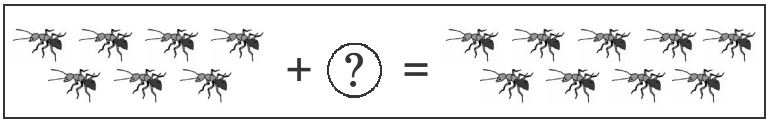

How many ants must replace the question mark?

(A) 1 (B) 2 (C) 3 (D) 4

3

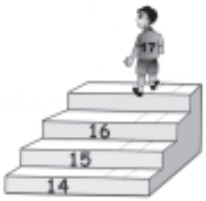

I am on 17. If I walk 4 numbers backwards, which number will I reach ?

(A) 13 (B) 14 (C) 15 (D) 16

4 **If** 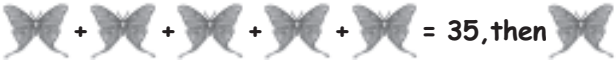 **= 35, then** **= ?**

(A) 4 (B) 5 (C) 7 (D) 6

5

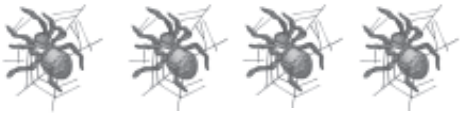

How many legs do 4 spiders have altogether?

(A) 28 (B) 16 (C) 24 (D) 32

6 **Which group has numbers in increasing order?**

(A) 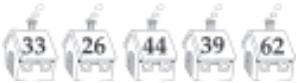

(B) 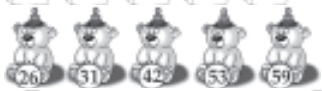

(C) 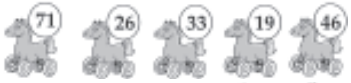

(D) 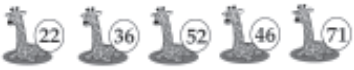

7

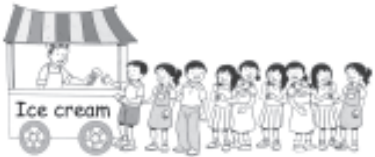

There are 9 children in a group. 2 of them are boys. How many girls are there in the group?

(A) 7 (B) 2 (C) 6 (D) 10

8 **Which set of crayons shows 24?**

(A) 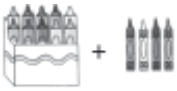

(B) 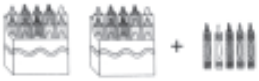

(C) 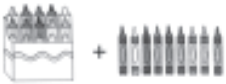

(D) 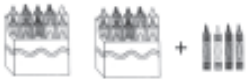

9

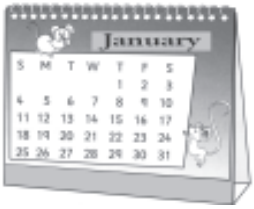

On which day does 21st of January fall in the given calender.

(A) Tuesday (B) Monday
(C) Wednesday (D) Friday

10

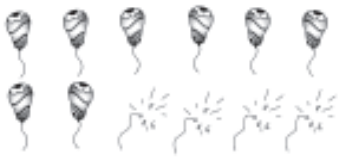

Anil had 12 balloons. If 4 balloons were burst, how many balloons are left with him?

(A) 7 (B) 8 (C) 6 (D) 9

11

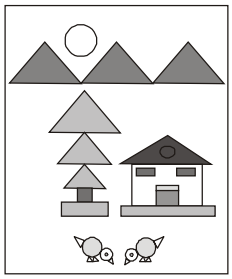

How many triangles are there in the given figure?

(A) 9 (B) 11 (C) 15 (D) 14

12 **Which clock shows 2 o' clock?**

(A) 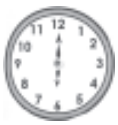 (B) 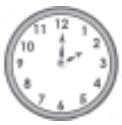 (C) 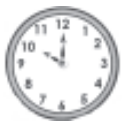 (D) 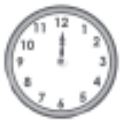

13 **Which of the following things has no side and no corners?**

(A) 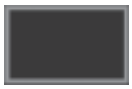 (B) 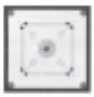 (C) 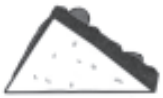 (D) 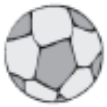

14

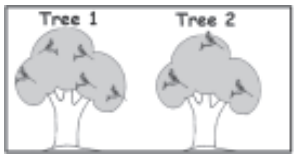

Observe the figure given.

Compare the number of birds on tree 1 and tree 2.

(A) 5 > 3 (B) 5 < 2 (C) 5 + 2 (D) 5 = 2

15

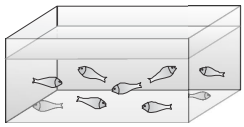

Count the number of fishes in the given aquarium.

(A) 7 (B) 8 (C) 9 (D) 10

16 **Identify the numeral written incorrectly in words.**

(A) 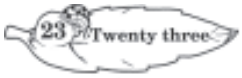

(B) 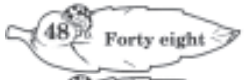

(C) 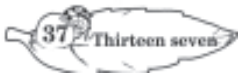

(D) 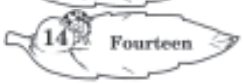

17 **Identify the set of numbers that is not true.**

(A) 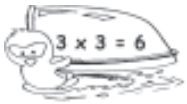

(B) 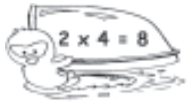

(C) 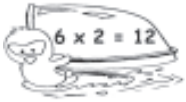

(D) 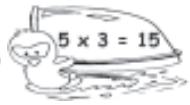

18 **Choose the mirror that matches the number 4.**

(A) 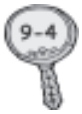

(B) 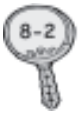

(C) 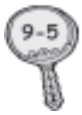

(D) 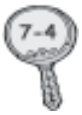

19

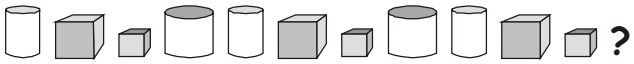

Find the missing shape.

(A) 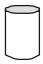 (B) 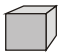 (C) 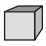 (D) 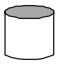

20

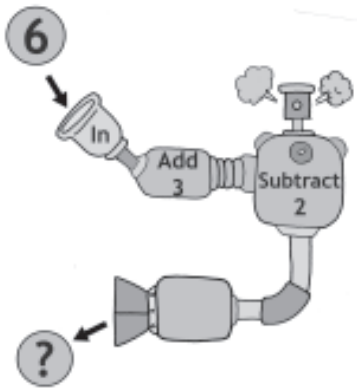

Which number comes out of the number machine?

(A) 7 (B) 6 (C) 5 (D) 8

21

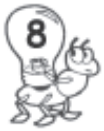

Identify the number that is the same as the given number.

(A) 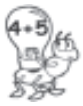

(B) 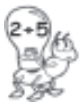

(C) 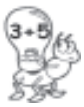

(D) 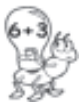

22

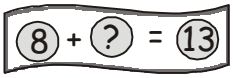

Which number makes the number sentence true?

(A) 4 (B) 5 (C) 3 (D) 6

23

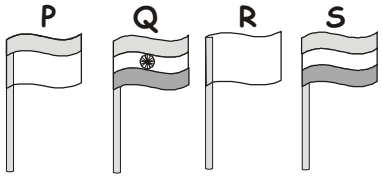

Which of the options shows the order in drawing a flag?

(A) P, S, Q, R
(B) S, R, P, Q
(C) R, P, S, Q
(D) R, S, Q, P

24

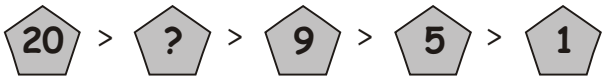

Which of the following numbers completes the given arrangement?

(A) 28 (B) 22 (C) 17 (D) 8

25

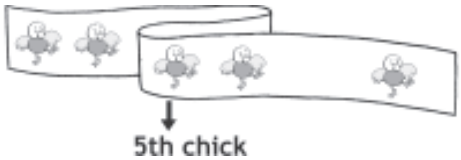

The picture given shows a folded strip of ribbon with chicks.

How many chicks are hidden?

(A) 2 (B) 3 (C) 4 (D) 5

Class : 1 *General Science*

26 **Which of the following is like a hot ball of fire?**

(A) The sun
(B) The moon
(C) The earth
(D) Both (A) and (B)

27 **Which of these is a living-thing?**

(A) River
(B) Earthworm
(C) Soil
(D) Sky

28 **In the given weather chart, which day is sunny and windy?**

Day	Monday	Tuesday	Wednesday	Thursday
Morning				
Afternoon				

(A) Monday (B) Tuesday
(C) Wednesday (D) Thursday

29 **Which of the following is NOT a fruit?**

(A) Lady's finger (B) Brinjal (C) Chilli (D) Onion

30 **At a traffic signal, vehicles move when the light is**

(A) red (B) blue (C) green (D) yellow

31 **What can we smell?**

(A) Food substances (B) Television

(C) Pencil (D) Kite

32

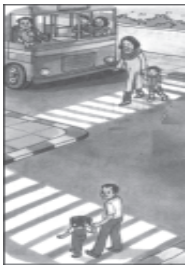

The figure given is a _____

(A) pedestrian crossing
(B) place where U-turns can be made
(C) speed limit zone
(D) no speed limit

33 **Which of the following is a creeper?**

(A) 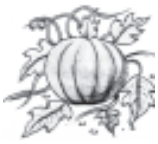
Pumpkin

(B) 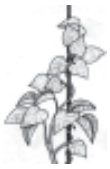
Money plant

(C) 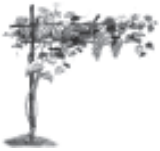
Grapevine

(D) 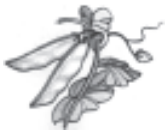
Bean

34 **Which of the following is a living thing?**

(A) 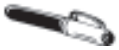
A pen

(B) 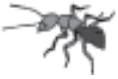
An ant

(C) 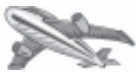
An aeroplane

(D) 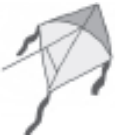
A kite

35 **Which of the following activities need air?**

(A) 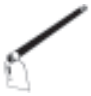

(B) 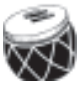

(C) 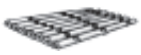

(D) 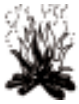

36 **Which of the following animals lives in a burrow?**

(A) 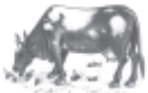 **Cow**
(B) 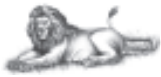 **Lion**
(C) 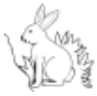 **Rabbit**
(D) 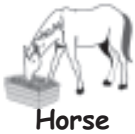 **Horse**

37 **Which part of our body helps us to smell a perfume?**

(A) 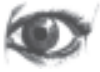 **Eye**
(B) 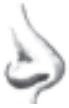 **Nose**
(C) 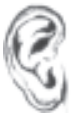 **Ear**
(D) 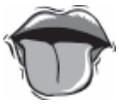 **Tongue**

38 **The animal that lives only on land is**

(A) 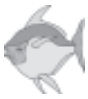 Fish
(B) 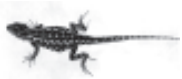 Lizard
(C) 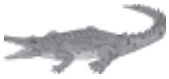 Crocodile
(D) 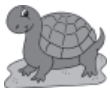 Tortoise

39 **Which of the following changes its shape everyday?**

(A) 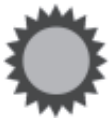 The Sun
(B) 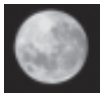 The Moon
(C) 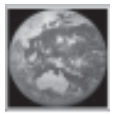 The Earth
(D) 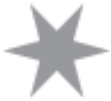 A Star

40 **Which of these animals is used to carry loads?**

(A) 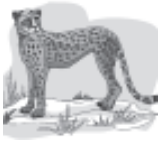 Cheetah
(B) 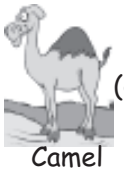 Camel
(C) 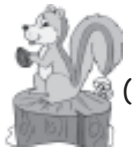 Squirrel
(D) 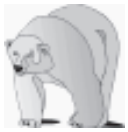 Bear